Name: _____

How Many Sides?

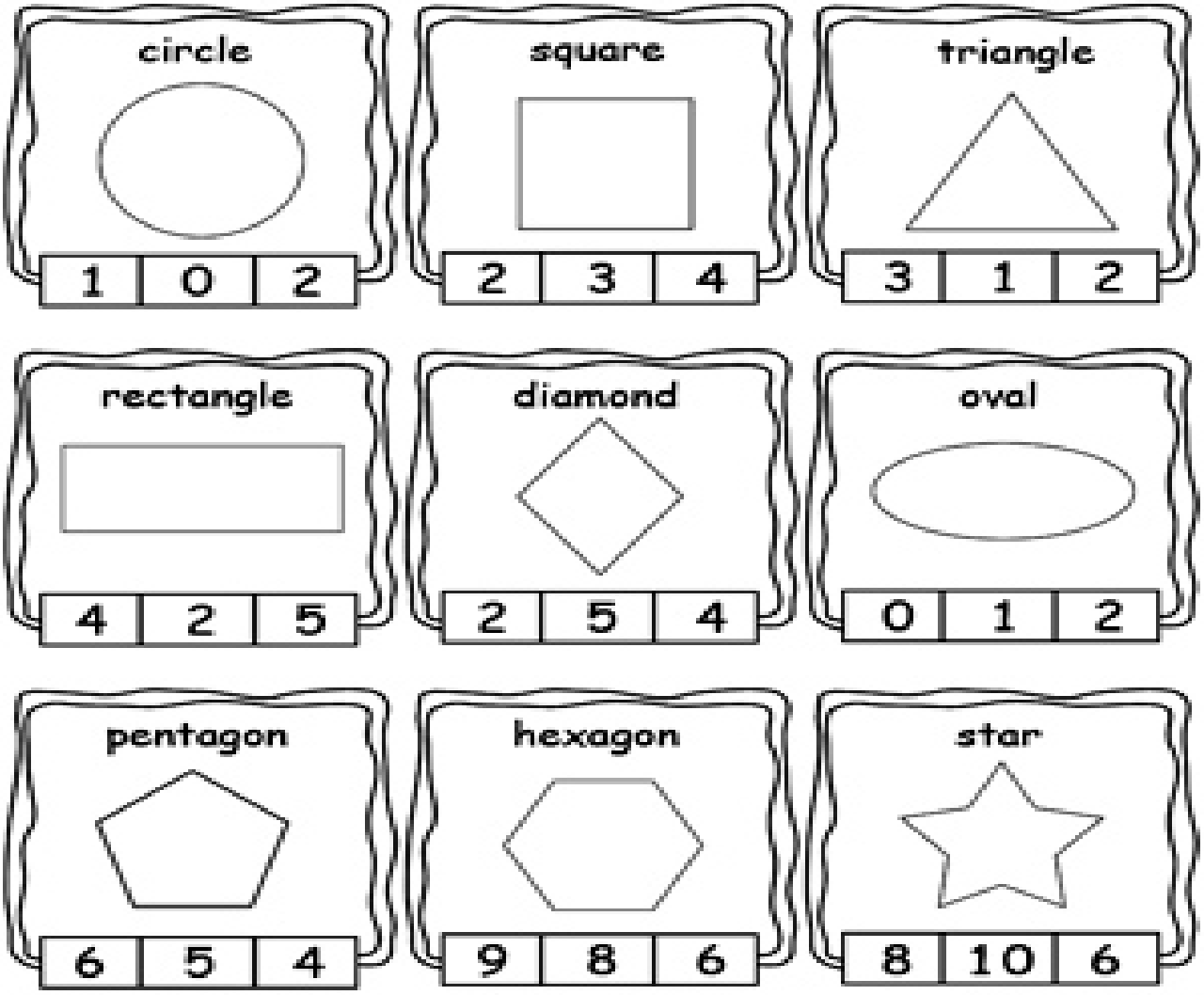

Count the sides of each shape and circle the correct number.

Copyright www.myteachingstation.com