Name:_____

Counting by Fives

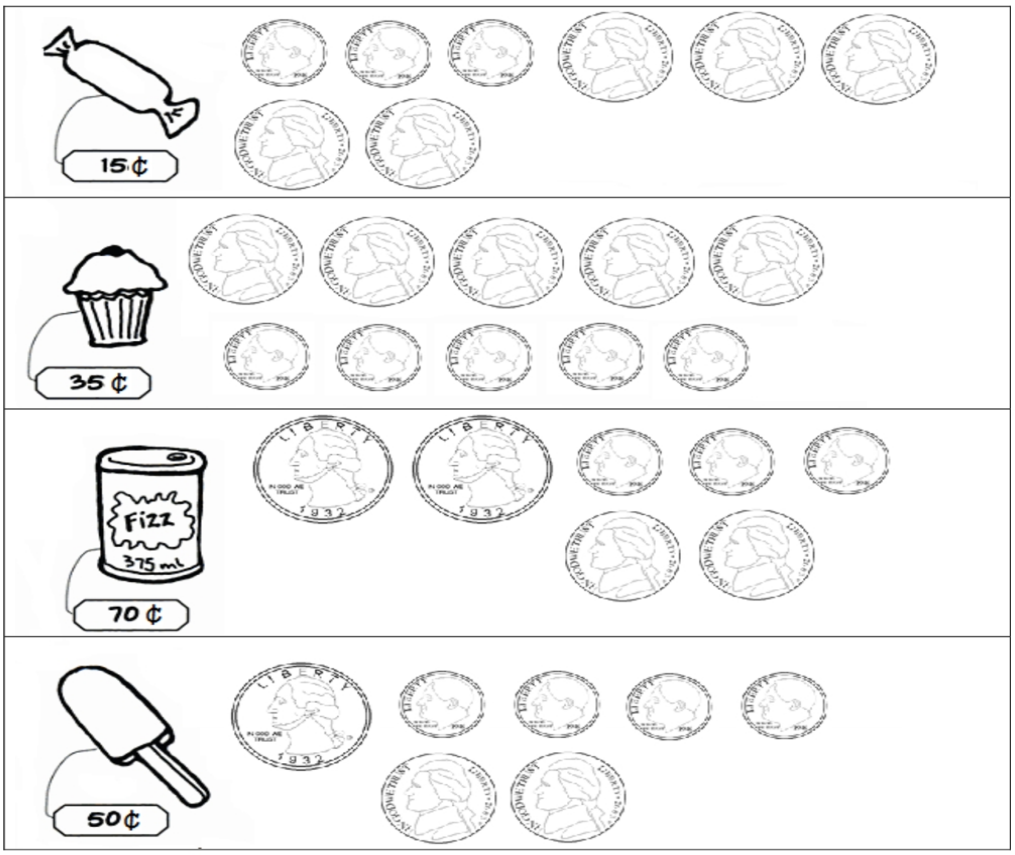

Directions: What coins would you need to pay? Circle the coins. ¢