3-dimensional shapes

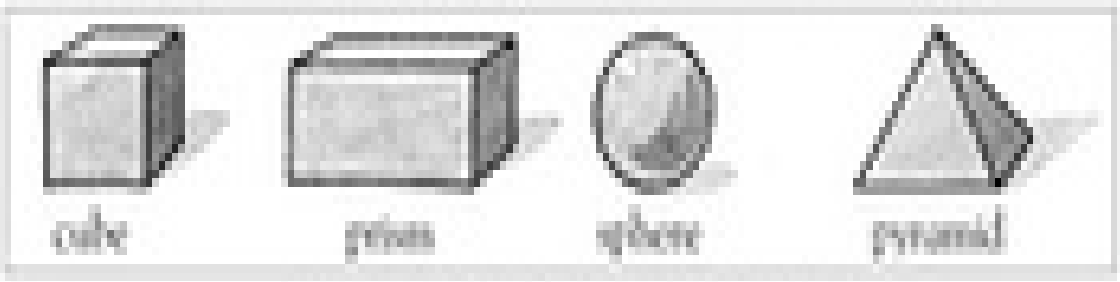

Match the shapes to the names.

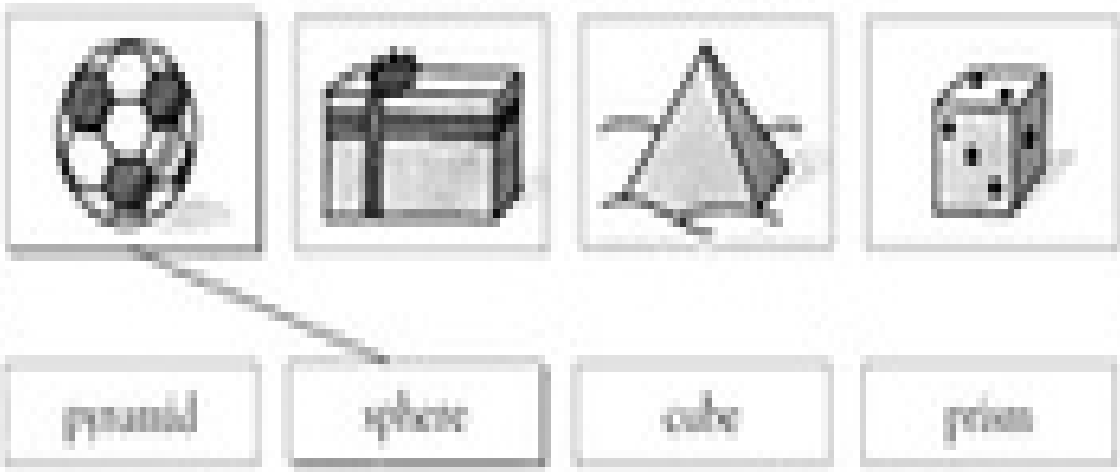

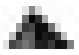

How many?

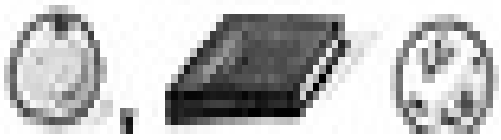

How many?