WHMIS Classification Symbols Quiz

Complete the following worksheet: Name:_____

_____
24

(A) This symbol represents	(B) It means that the material...(Risks)	(C) Precautions
1. 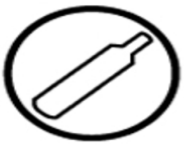 Name_____		
2. 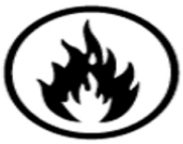 Name_____		
3. 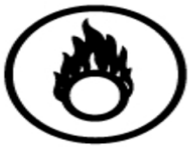 Name_____		
4. 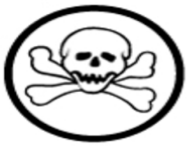 Name_____		