Directions: Determine the area of each shape by counting the blocks inside each shape.

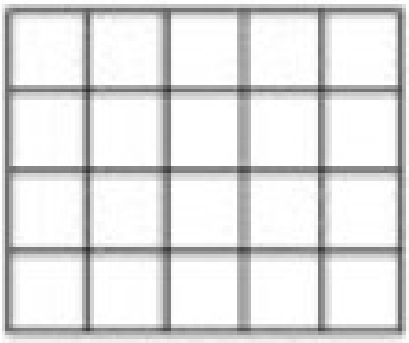

The area of this shape is

_____ cubic cm.

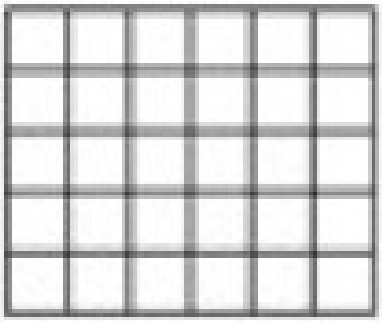

The area of this shape is

_____ cubic ft.

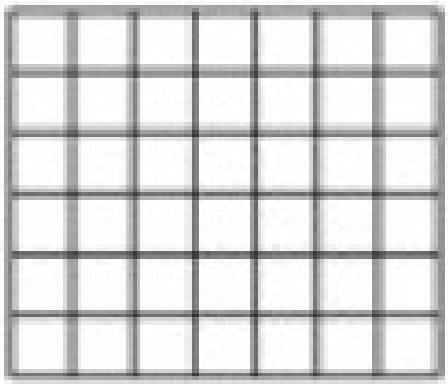

The area of this shape is

_____ cubic in.

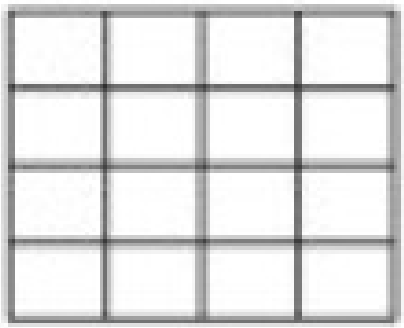

The area of this shape is

_____ cubic in.