Name:_____

Butterfly Math

Count the dots on each wing. Then find the sum.

1.

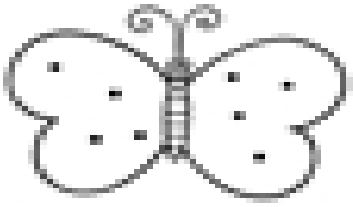

_____ + _____ = _____

2.

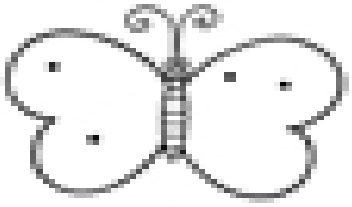

_____ + _____ = _____

3.

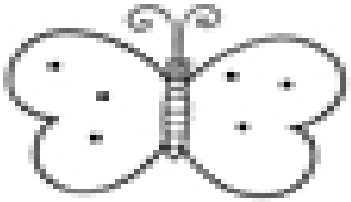

_____ + _____ = _____

4.

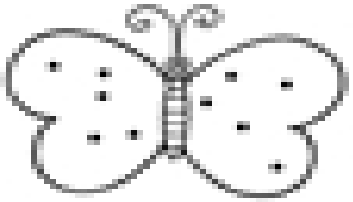

_____ + _____ = _____