



## QUESTION




Find the surface area of a square pyramid with a base side length of 10 units and a height of 12 units.

ANSWER


1.




2.




3.



4.



5.



6.

