Geometry Worksheet-Section 5.7 Warm up

Name:_____

DAY ONE: Basics of the Pythagorean Theorem

I. Find the missing length of each right triangle. **Show your work.**

1. 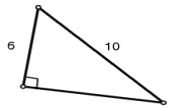	2. 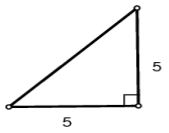	3. 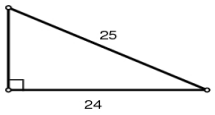
4.. 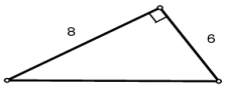	5. 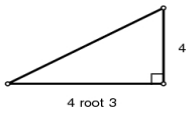	6. 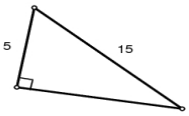
7. 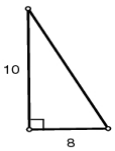	8. 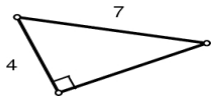	9.. 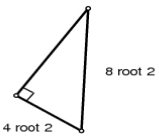