Find the Missing Angle

Cut out each of these pictures, stick them in your book and then find the missing angle, giving an explanation of why it is that angle including any assumptions you may have made. None of them are drawn to scale.

1.

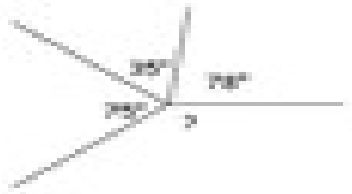

2.

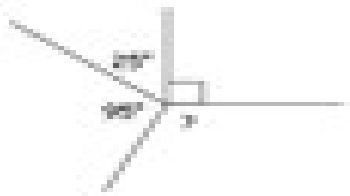

3.

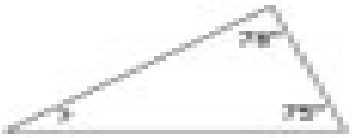

4.

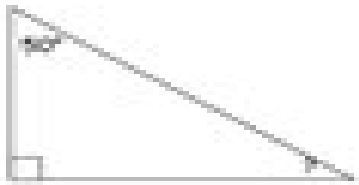

5.

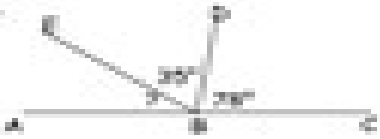

6.

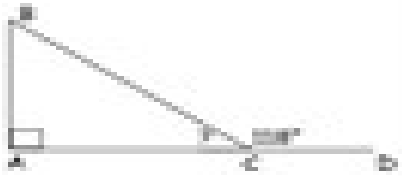

© Teachitnow and Andy Neville. Some rights reserved. See http://www.flickr.com/creativecommons/licenses/by-nc-nd/2.0/