Name : _____ Score : _____

## Tens & Ones

Write the number formed by base ten blocks.

1) 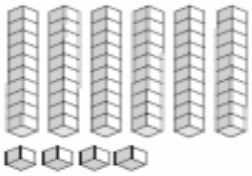

_____

2) 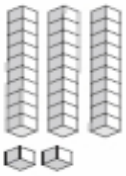

_____

3) 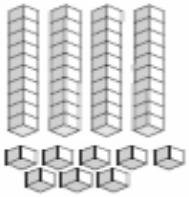

_____

4) 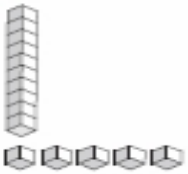

_____

5) 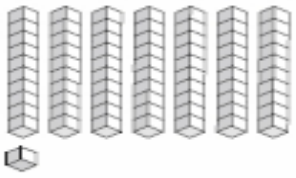

_____

6) 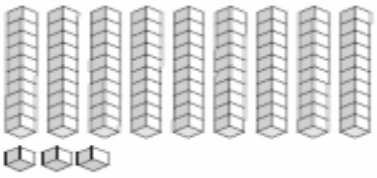

_____

7) 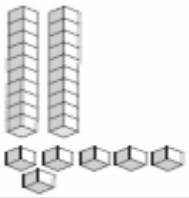

_____

8) 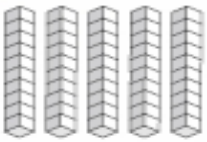

_____