Name - _____

Building Ten

Directions: Count and write the number.

1. _____ + _____ = _____
2. _____ + _____ = _____
3. _____ + _____ = _____
4. _____ + _____ = _____
5. _____ + _____ = _____
6. _____ + _____ = _____
7. _____ + _____ = _____
8. _____ + _____ = _____
9. _____ + _____ = _____
10. _____ + _____ = _____

Free Series - Building 10 - Introduction to Addition