Name _____ Date _____

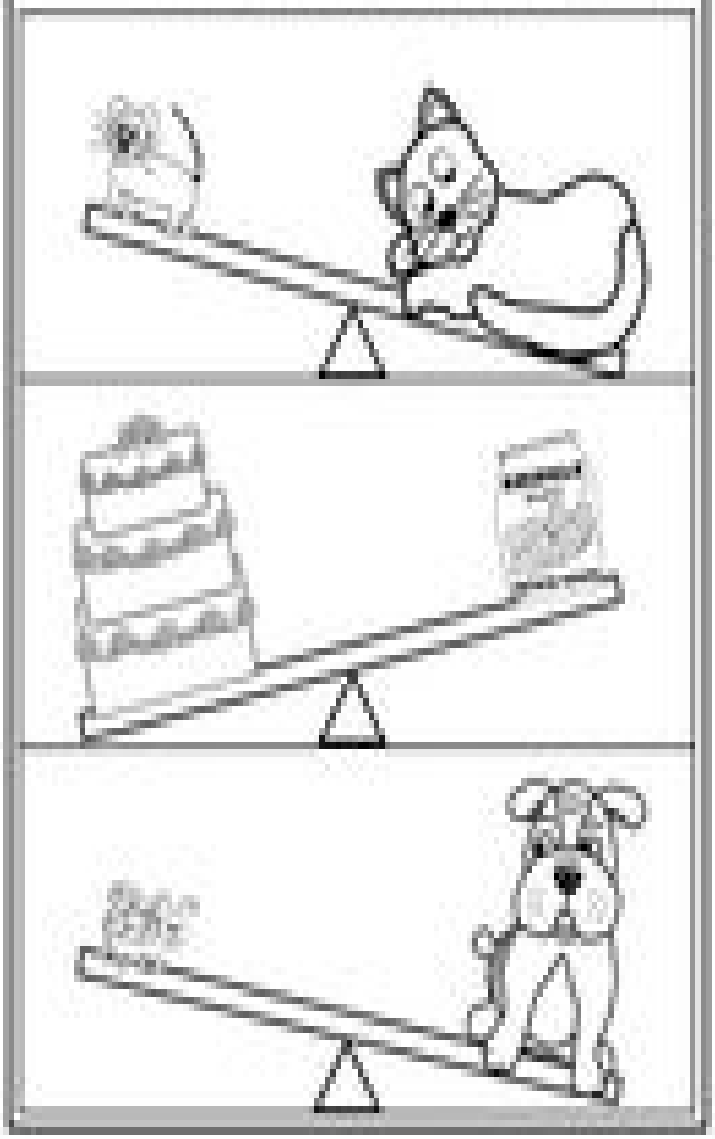

In each pair, color the object that is heavier.

# weight

When we measure the weight of something, we find out how heavy it is.

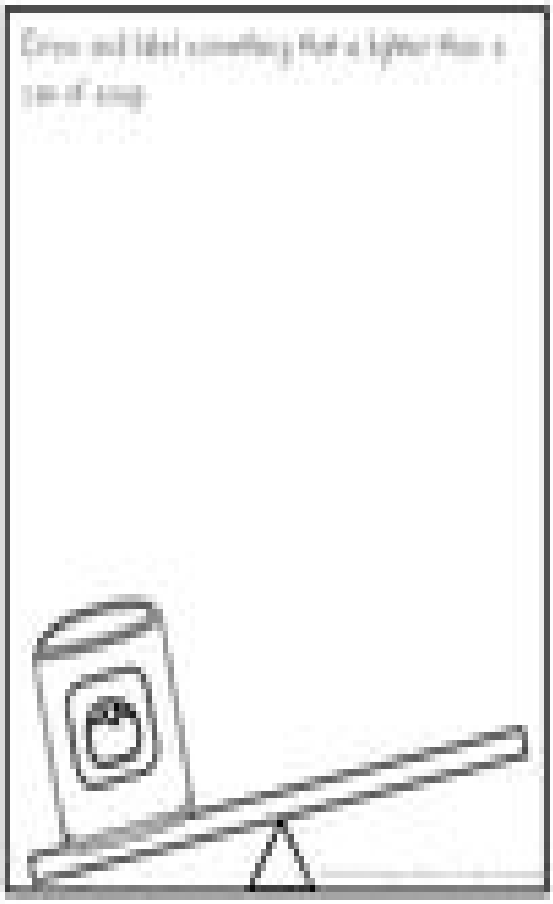

Draw and label something that is lighter than a can of soup.