Draw a circle around groups of tens. Write the number of tens and the number of ones on the lines below.

Example

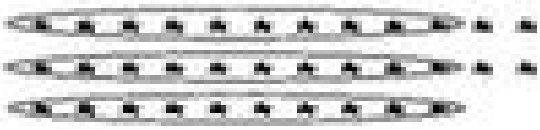

3 tens 4 ones

a.

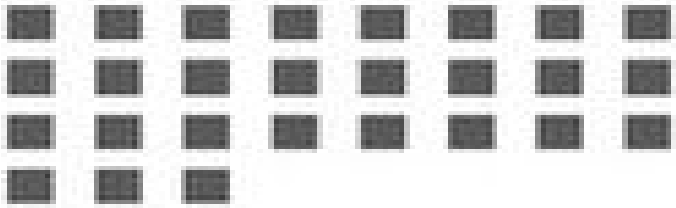

_____ tens _____ ones

b.

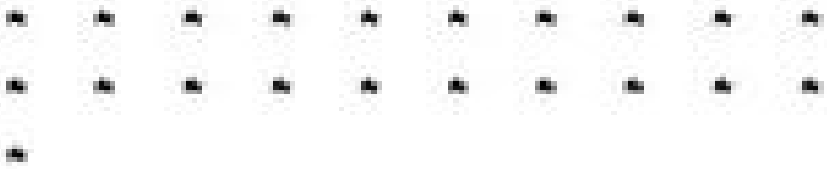

_____ tens _____ ones

c.

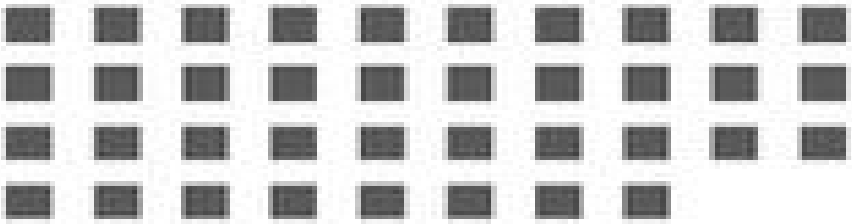

_____ tens _____ ones