What time is it?

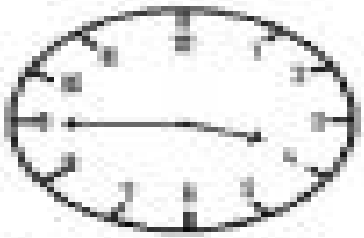

It's quarter to four.

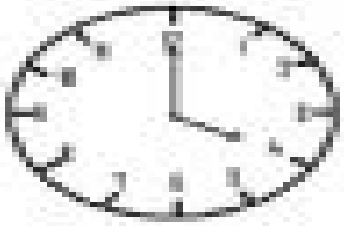

It's four o'clock.

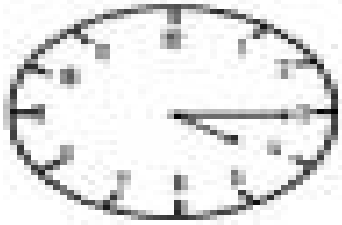

It's quarter past four.

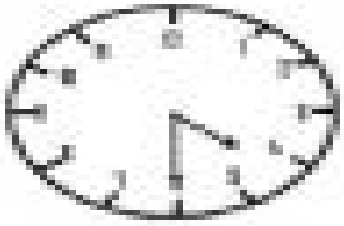

It's half past four.

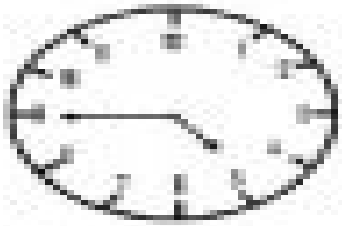

It's quarter to five.

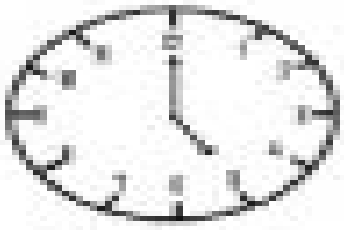

It's five o'clock.