Name : _____ Score : _____

Teacher : _____ Date : _____

## Sketch and Write the Equation For Each Line

1)

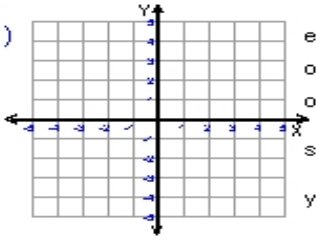

equation _____

ordererd pair = (2,4)

ordererd pair = (1,0)

slope (m) = _____

y-intercept = - 4

2)

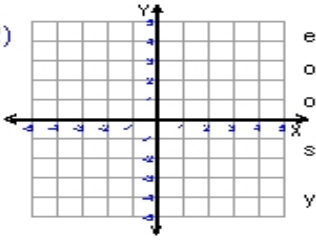

equation _____

ordererd pair = (-4,-1)

ordererd pair = (2,4)

slope (m) = _____

y-intercept = 3

3)

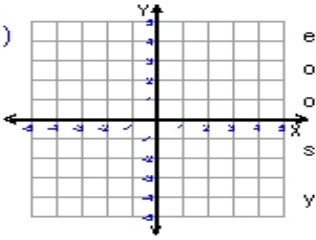

equation _____

ordererd pair = (3,3)

ordererd pair = (-3,-1)

slope (m) = _____

y-intercept = 1

4)

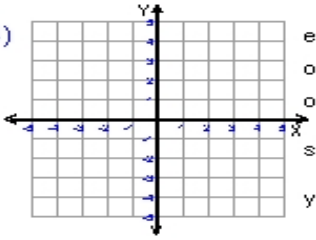

equation _____

ordererd pair = (3,-3)

ordererd pair = (-3,5)

slope (m) = _____

y-intercept = 1

5)

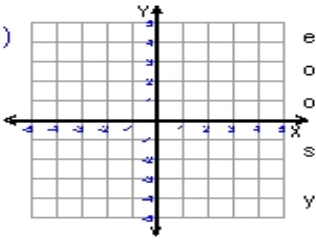

equation _____

ordererd pair = (5,-4)

ordererd pair = (-5,0)

slope (m) = _____

y-intercept = - 2

6)

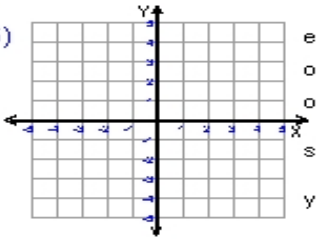

equation _____

ordererd pair = (2,-4)

ordererd pair = (1,0)

slope (m) = _____

y-intercept = 4

7)

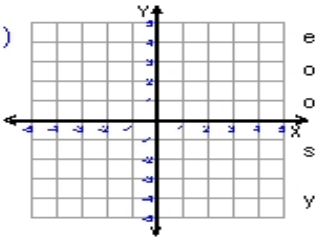

equation _____

ordererd pair = (3,0)

ordererd pair = (-1,4)

slope (m) = _____

y-intercept = 3

8)

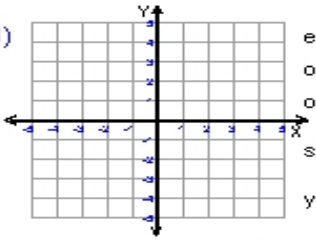

equation _____

ordererd pair = (-3,3)

ordererd pair = (3,-5)

slope (m) = _____

y-intercept = - 1

Math-Aids.Com