Name: _____ Date: _____

Describing Quadrilaterals Quiz

Write the name a descriptive attributes for each shape.

	Name	Description of Sides	Description of Angles
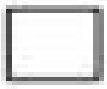			
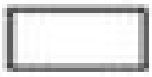			
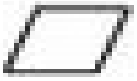			
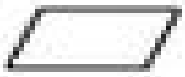			
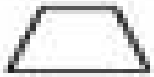			
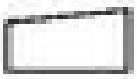			
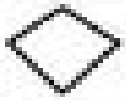			

Helpful Terms:

Adjacent	Opposite	Rhombus
Congruent	Parallel	Right
Equal	Parallelogram	Square
Isosceles	Rectangle	Trapezoid