Name _____

A Cone for Cow

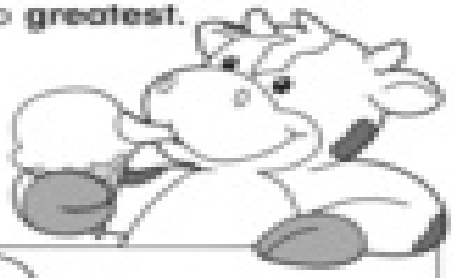

Write the numbers from **least** to **greatest**.

7 9 8 _____, _____, _____	
4 3 5 _____, _____, _____	11 13 12 _____, _____, _____
15 16 14 _____, _____, _____	22 24 23 _____, _____, _____
18 20 19 _____, _____, _____	9 10 8 _____, _____, _____
25 26 24 _____, _____, _____	29 30 28 _____, _____, _____

Bonus: Write the following numbers from **greatest** to **least**: 18, 30, 14