Fractions

Write the fraction that the shaded portion of each shape represents.

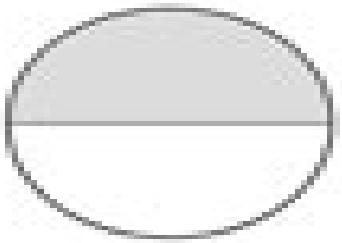

= ☐

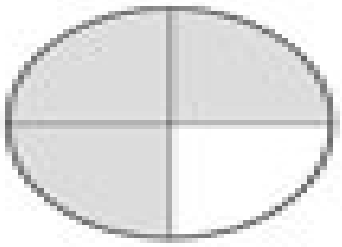

= ☐

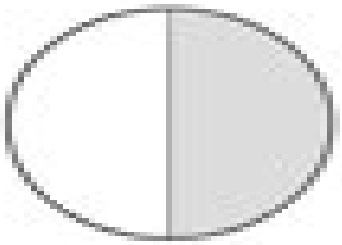

= ☐

www.kidzpark.com