Name _____

# Pumpkin Picture Graph

Read the picture graph and answer the questions.

| | |
|---|---|
| Jake | |
| Harry | |
| Nicole | |
| Liz | |
| Marty | |

Each = 1 pumpkin

1. Marty had _____ pumpkin.
2. Harry had _____ pumpkins.
3. Jake had _____ pumpkins.
4. Liz had _____ pumpkins.
5. Nicole had _____ pumpkins.
6. Who had the most pumpkins? _____
7. Who had the fewest pumpkins? _____
8. Who had more pumpkins than Nicole? _____