Name: _____

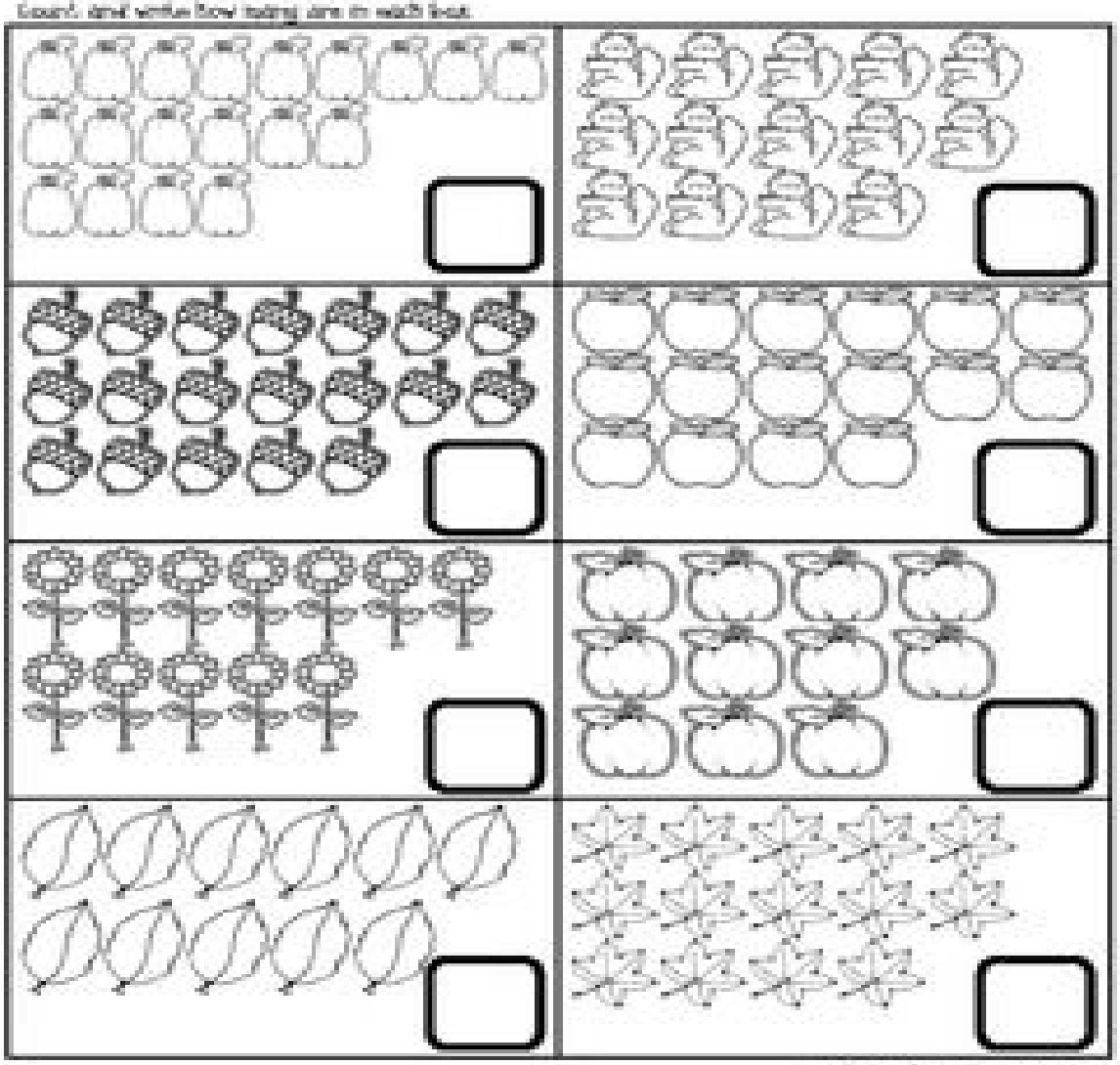

Count and write how many are in each box.

© Shaker Bible Club – 2012