Counting 10–20

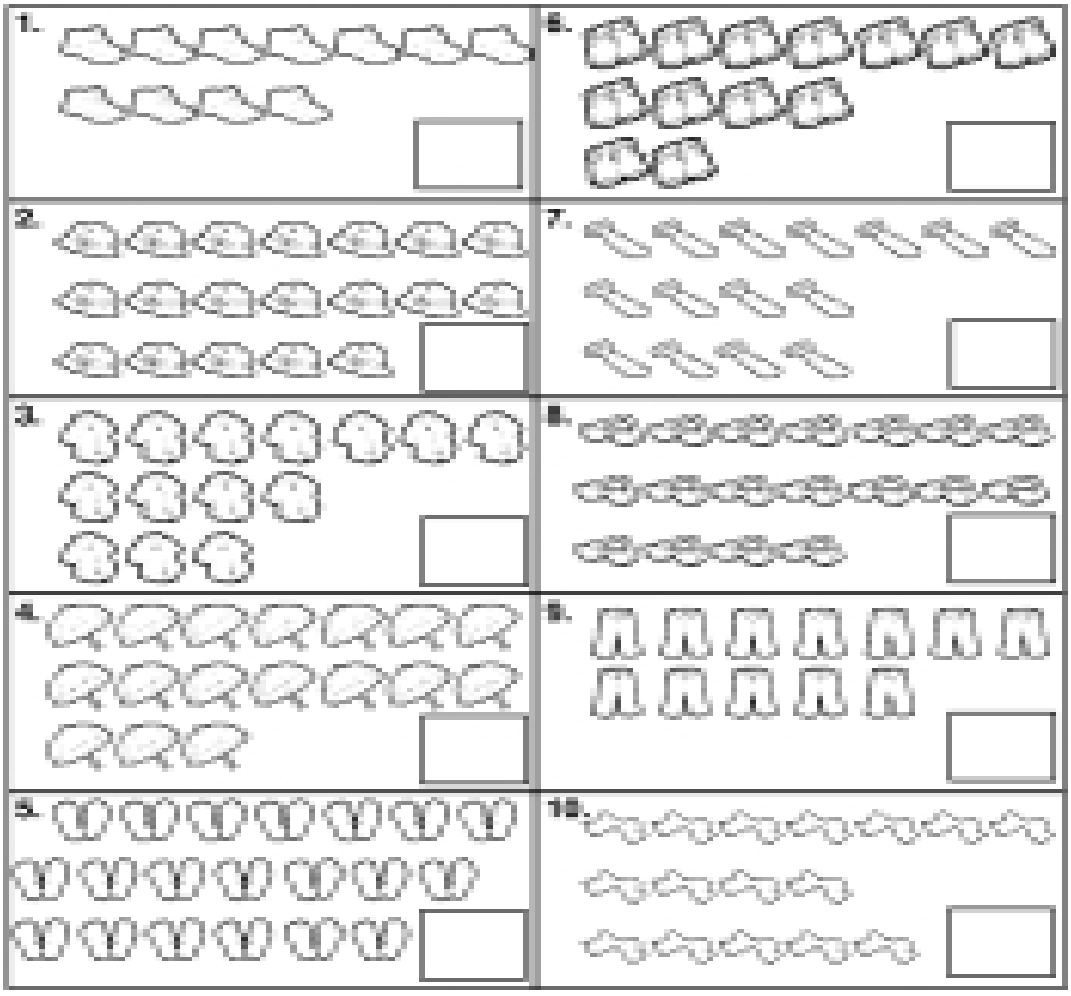

Directions: Count how many objects are in each set. Write the number in the box.