Name:

Adding Multiples of 10c

Break down the following coins into 10 cent pieces. Then add (skip count by 10s) the first two boxes together and write the total amount in the last box!

1.	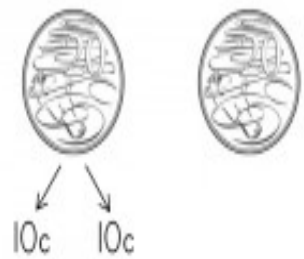	+	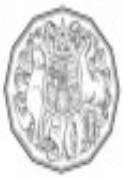	=	_____ cents
2.	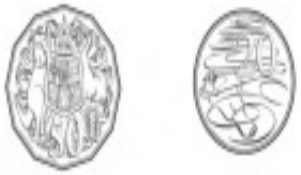	+	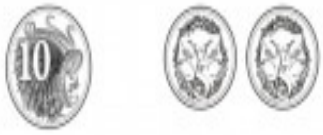	=	_____ cents
3.	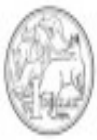	+	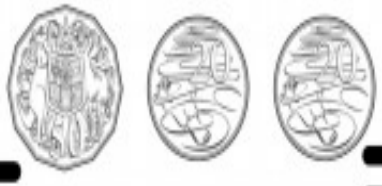	=	_____ cents OR $___ . ____ cents