Name:_____

Write the Missing Number

1. 5 + ◯ = 6
2. 3 + ◯ = 8
3. 6 + ◯ = 8
4. 2 + ◯ = 9
5. 4 + ◯ = 9
6. 5 + ◯ = 10
7. 1 + ◯ = 7
8. 6 + ◯ = 8
9. 2 + ◯ = 9
10. 4 + ◯ = 7
11. 2 + ◯ = 9
12. 8 + ◯ = 9

Teachers Notebook