Counting – Number Words

Class _____ **Name** _____

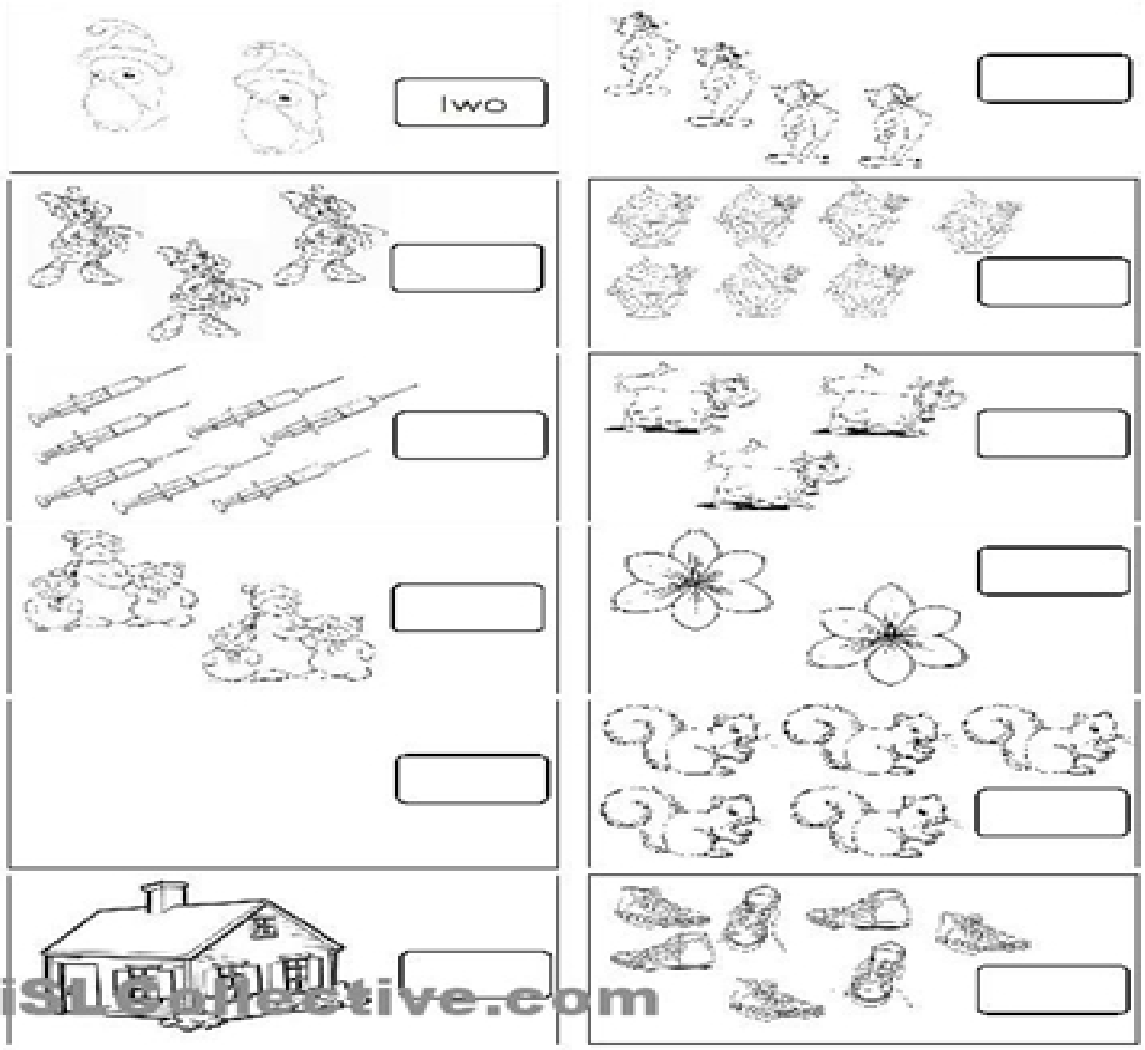

Count the objects in each box and **write the number word that shows how many**. The first one is done as an example:

isl6primitive.com