Name : _____ Score : _____

Tens & Ones

How many tens can you form? Also find the ones that left over.

1)

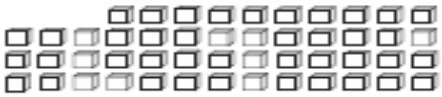

_____ tens _____ ones

2)

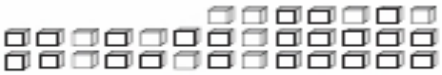

_____ tens _____ ones

3)

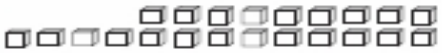

_____ tens _____ ones

4)

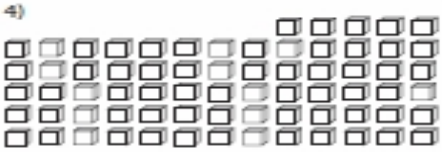

_____ tens _____ ones

5)

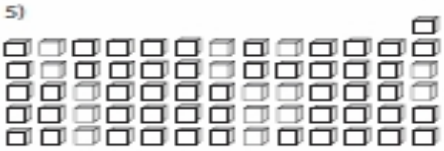

_____ tens _____ ones

6)

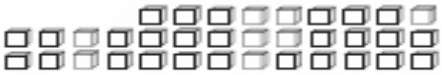

_____ tens _____ ones

7)

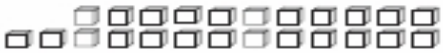

_____ tens _____ ones

8)

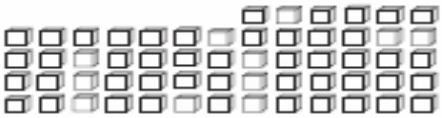

_____ tens _____ ones