











Name _____

How many sides?



Count the sides on the shape and dot or color the matching numeral.

 ② ③ ④	 ① ②	 ③ ④ ⑥
 ③ ④ ⑥	 ③ ④ ⑥	 ③ ④ ⑥
 ① ②	 ② ③ ④	 ③ ④ ⑥