Name _____ Date _____

# ELAPSED TIME

Find the elapsed time for each problem!

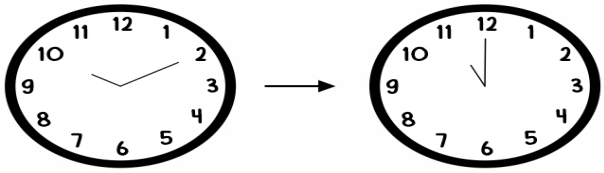

Time Elapsed

50 minutes

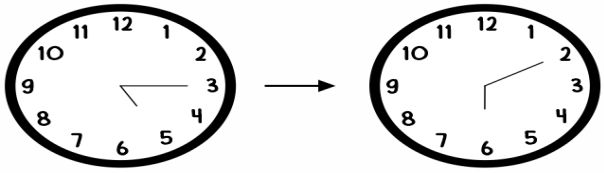

Time Elapsed

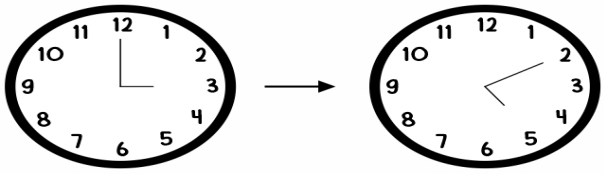

Time Elapsed

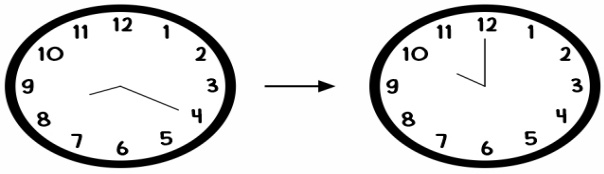

Time Elapsed

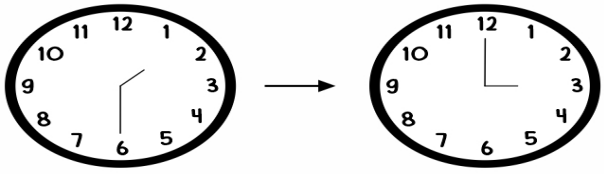

Time Elapsed