Name _____ Date _____

Desert Trail

Follow the path of numbers on each trail. How do the numbers fit a pattern? Write numbers on the lines to complete each pattern. Then write the "pattern rule." The first one is done for you.

1. 3 4 5 6 7 8 9 10 11 12 13

Rule: +1

2. 4 6 ___ 10 12 ___ 16 ___ 20

Rule: _____

3. 3 6 ___ 12 15 ___ 21 ___

Rule: _____

4. 5 10 ___ 20 25 ___ 35 ___

Rule: _____