Name _____ Date _____

ELAPSED TIME

Work out the elapsed time between the times on the two clocks!

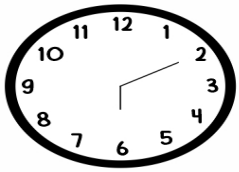
to
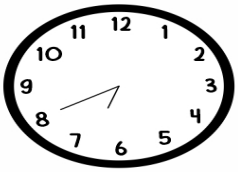

30 minutes

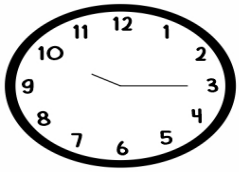
to
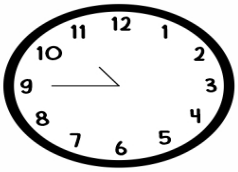

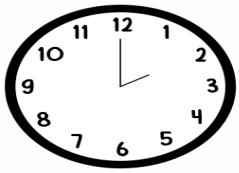
to
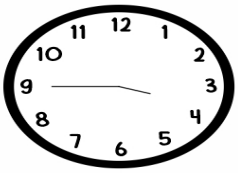

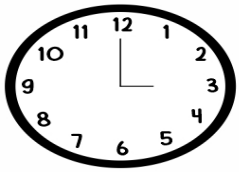
to
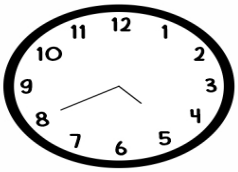

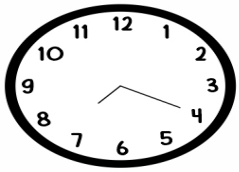
to
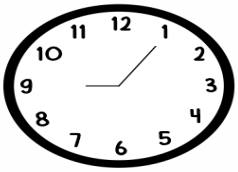