ELAPSED TIME

Find the elapsed time for each problem!

Name _____

Date _____

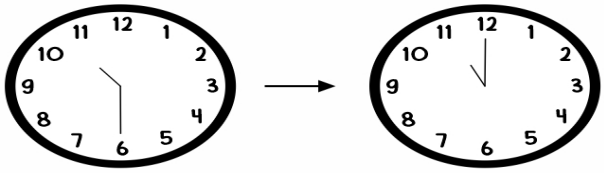

Time Elapsed

30 minutes

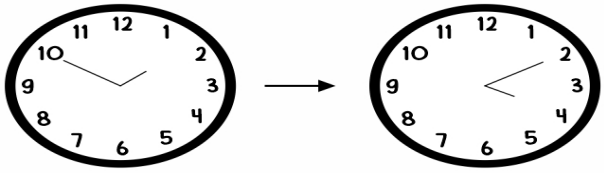

Time Elapsed

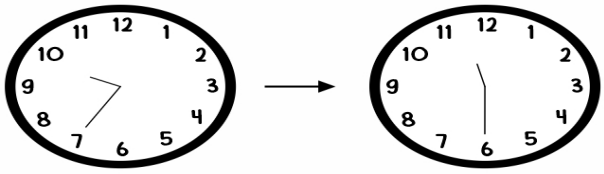

Time Elapsed

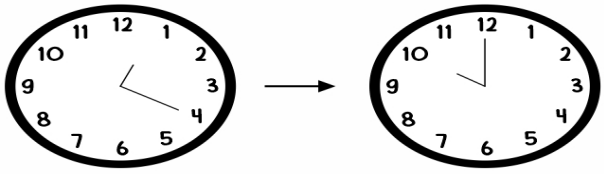

Time Elapsed

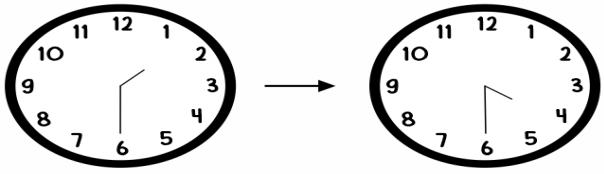

Time Elapsed