Name:

Skip counting by 5's: cut and paste the missing numbers.

5	10		20	
	35	40		50
55		65	70	
80	85			100

30	60	15	90
75	25	95	45