Worksheet # 1 Name:

Add the coins and put the cents sign in.

1. 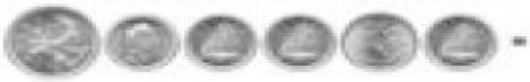 =

2. 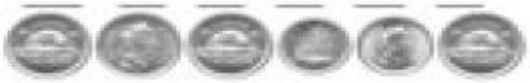 =

3. 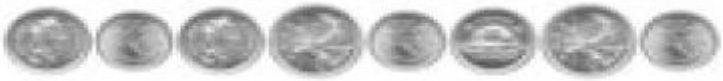 =

4. 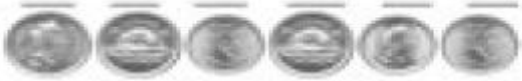 =

5. 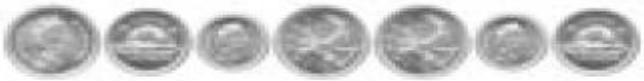 =

6. 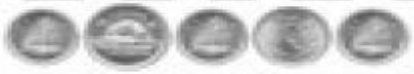 =

7. 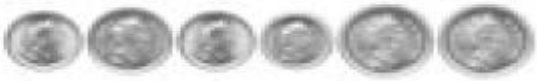 =

8. 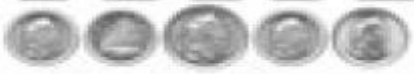 =

9. 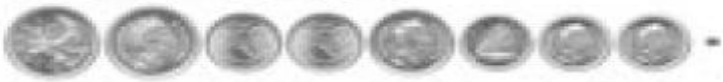 =

10. 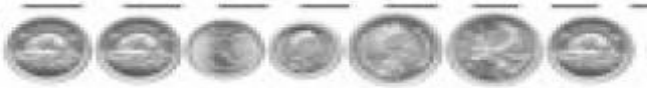 =