Name: _____ Monday

Math Practice: Area (3.MD.6)

Find the area of each rectangle.

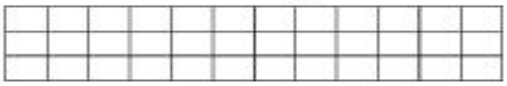

_____ square units

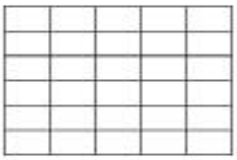

_____ square units

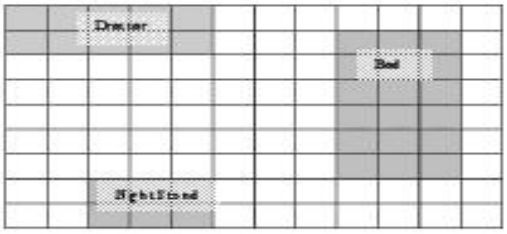

Susan is making a floor plan of her bedroom. Answer the questions about Susan's bedroom.

What is the area of Susan's bed? _____

What is the area of Susan's night stand? _____

What is the area of Susan's dresser? _____

☐ = 1 square foot

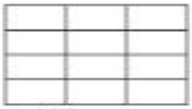

Figure A

Look at figure A and B below. Zack says that Figure A and Figure B do not have equal areas. Is Zack correct? Explain your thinking.

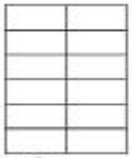

Figure B

☐ = 1 square inch

Area of Figure A _____

Area of Figure B _____

_____

_____

_____

_____

_____

_____

_____

_____

_____

Created by E. Gear © 2011