Name: _____

Directions: Write how many tens and ones you see. Then write how many in all.

1. 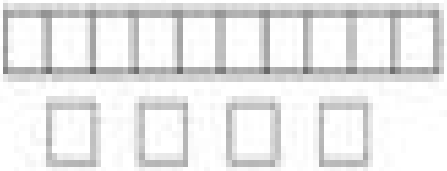 ___ tens ___ ones ___ in all	2. 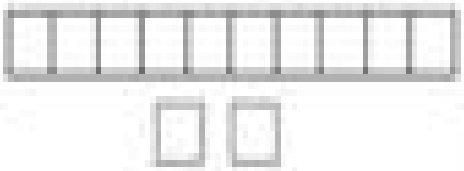 ___ tens ___ ones ___ in all
3. 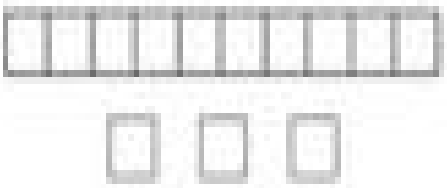 ___ tens ___ ones ___ in all	4. 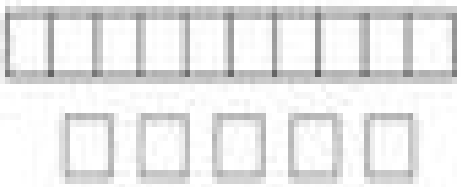 ___ tens ___ ones ___ in all

Created by Maria Mariano