Name: _____

Worksheet #5

Show the different ways you can make the money amounts. The first one is done for you.

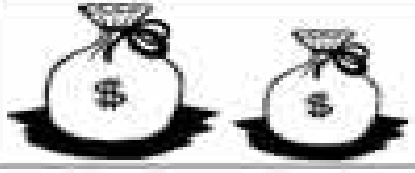	1 cent	5 cents	10 cents	25 cents
.39 ¢	4		1	1
.39 ¢	4	1	3	
.07 ¢				
.07 ¢				
.13 ¢				
.13 ¢				
.13 ¢				
.23 ¢				
.23 ¢				
.23 ¢				
.05 ¢				
.05 ¢				

Score: /10