Name_____

Counting Pennies

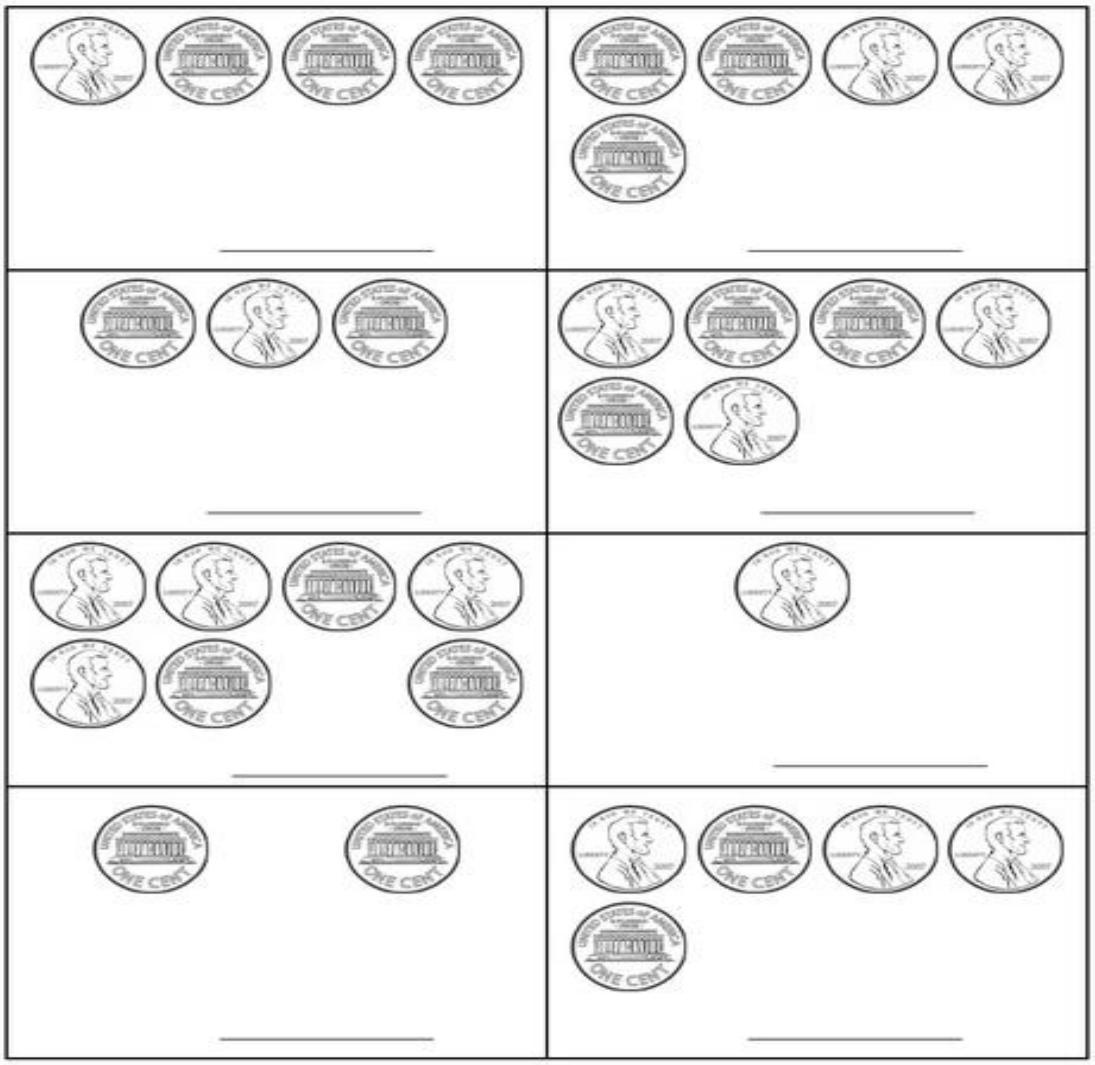

Count.

Write how much.