Name _____

Write the ordinal number next to each planet.

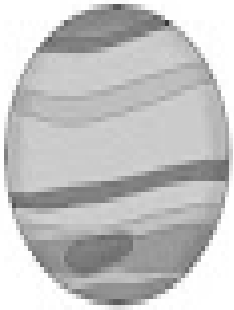

Jupiter

_____

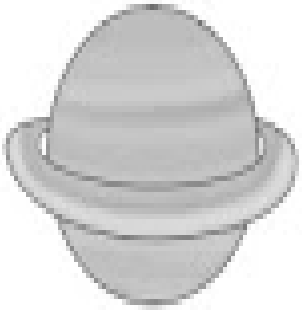

Saturn

_____

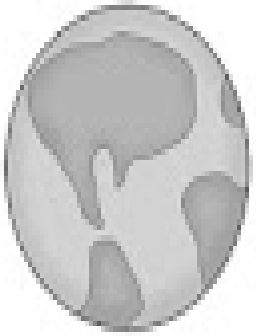

Earth

_____

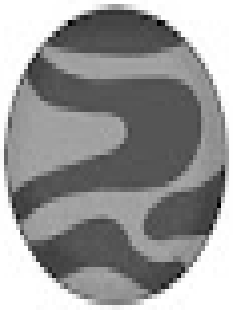

Neptune

_____

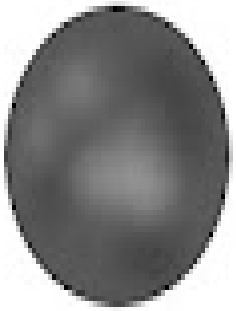

Mars

_____

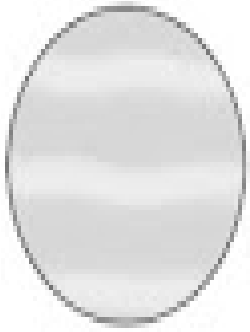

Venus

_____

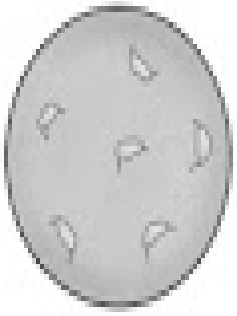

Mercury

_____

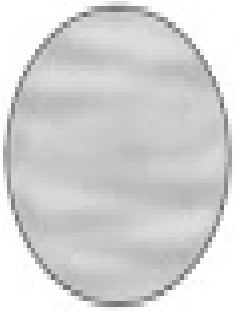

Uranus

_____