Name:

Canadian Money Worksheets

What is the total value of the coins?

1. 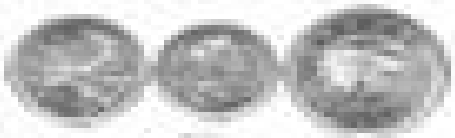 =

2. 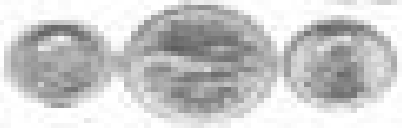 =

3. 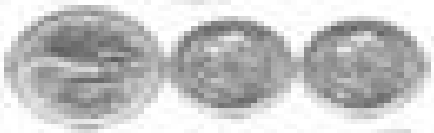 =

4. 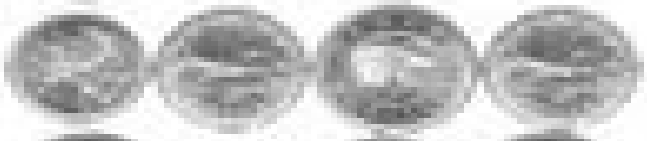 =

5. 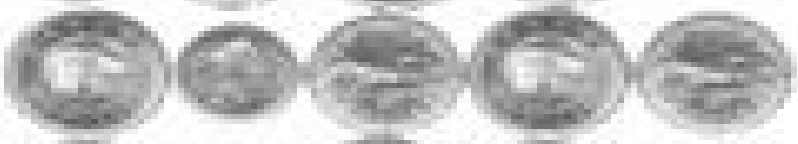 =

6. 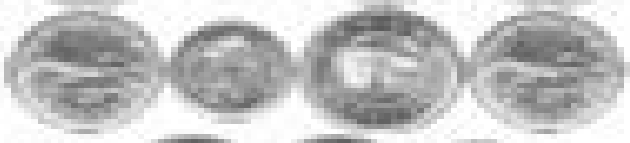 =

7. 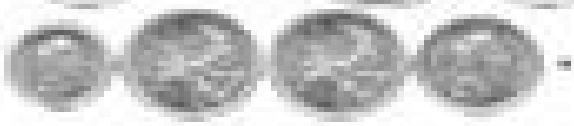 =

8. 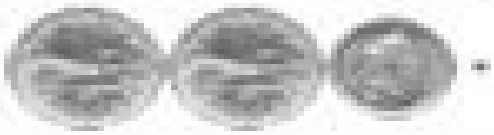 =

Copyright © SuperTeacherWorksheets.com