**3D Practice Worksheet** **Homework #9GO - 7**

| Setup the formulas to find the *Surface Area* and *Volume*. | | |
|---|---|---|
| 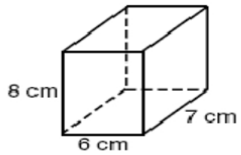 | 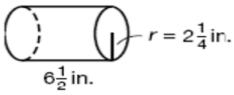 | 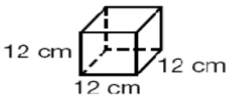 |
| V = | V = | V = |
| SA = | SA = | SA = |

| Setup the formulas to find the *Volume*. | | |
|---|---|---|
| 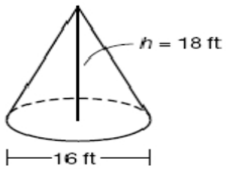 | 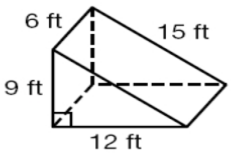 | 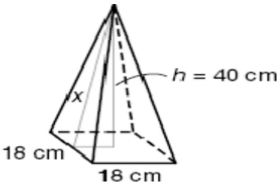 |
| V = | V = | V = |

| Setup the formulas to find the *Volume and solve*. | | |
|---|---|---|
| 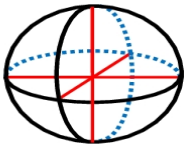 | 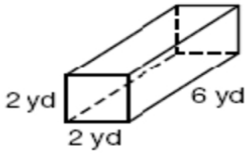 | 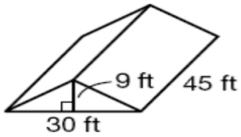 |
| V = | V = | V = |
| *Work* | *Work* | *Work* |