K.OA.A.4 Name:

Making 10!

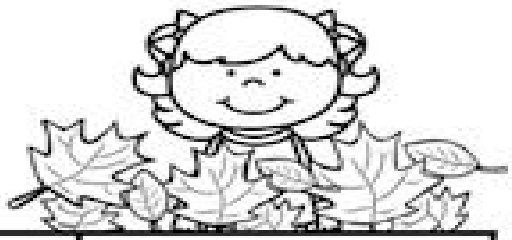

Count how many more to make 10.
Write the number to make 10.

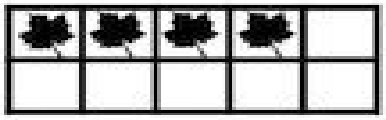 4 + ☐ = 10	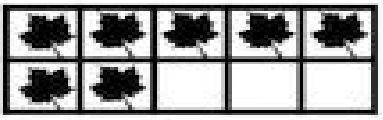 7 + ☐ = 10	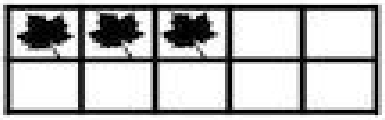 3 + ☐ = 10
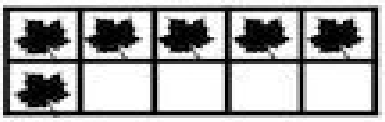 6 + ☐ = 10	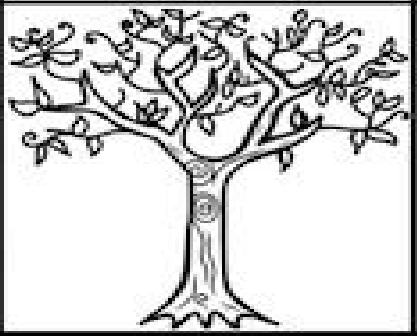	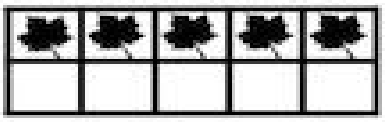 5 + ☐ = 10
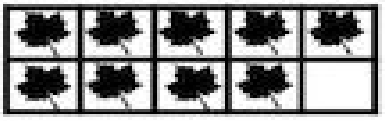 9 + ☐ = 10	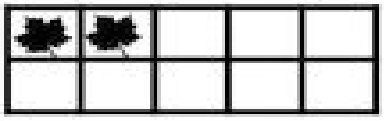 2 + ☐ = 10	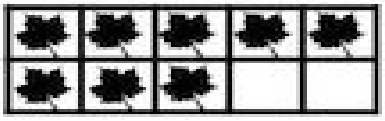 8 + ☐ = 10