K.MD.A.1 Name:

Back to School Units

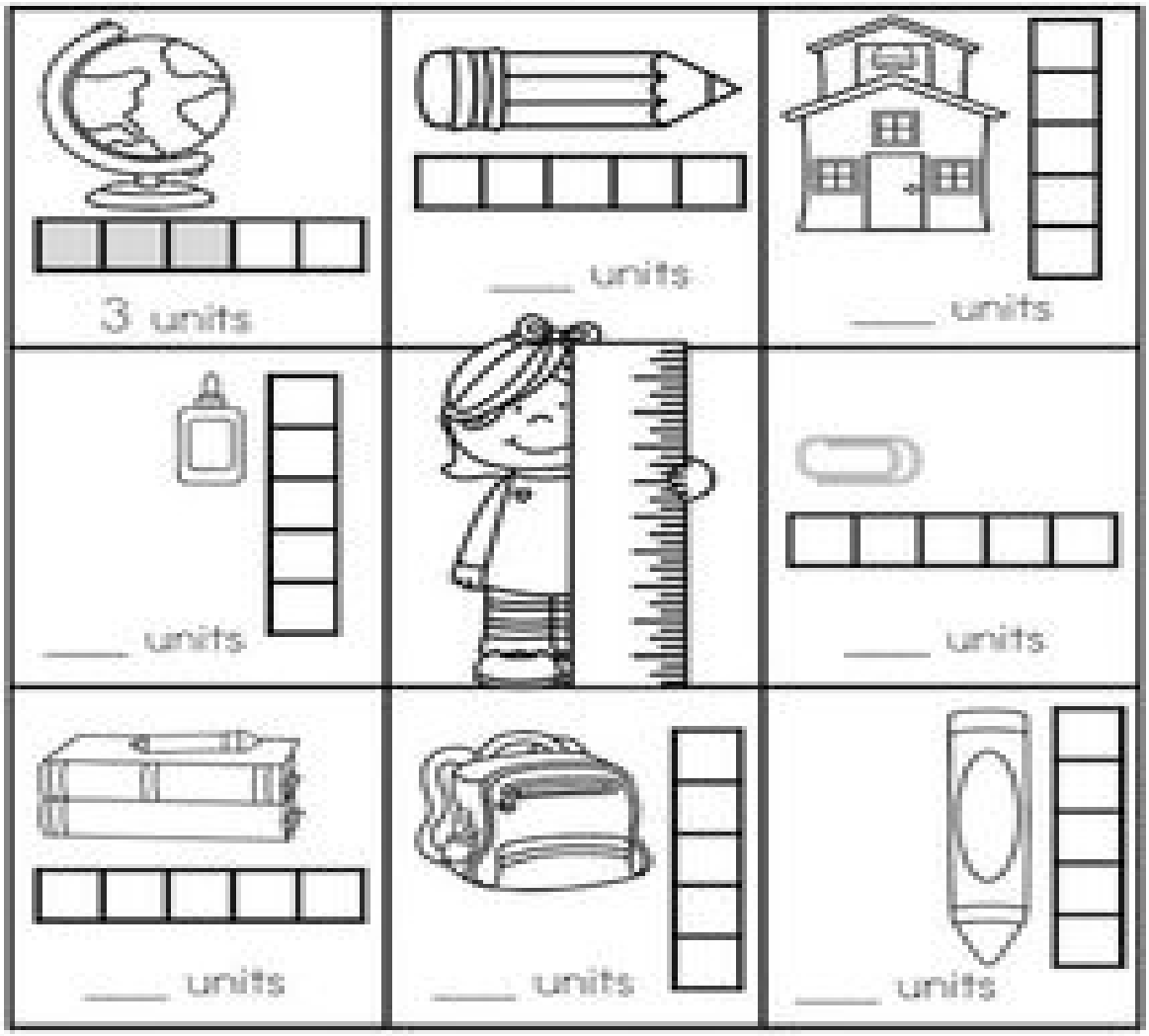

Write how many units each object is.