Name _____ Page 1

Look carefully at some 3-D shapes and fill in the spaces in the table below.

Shape Name	Shape Picture	Number of triangular faces	Number of rectangular faces (including squares)	Number of hexagonal faces	Number of octagonal faces
Cube	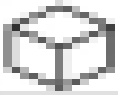	0	6	0	0
Cuboid	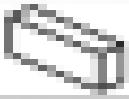				
Triangular prism	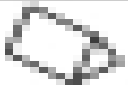				
Hexagonal prism	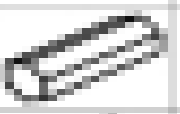				
Octagonal prism	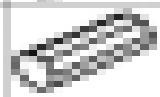				
Square based pyramid	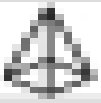				
Tetrahedron	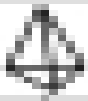				
Octahedron	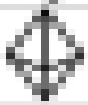				