Name:_____

Picture Addition

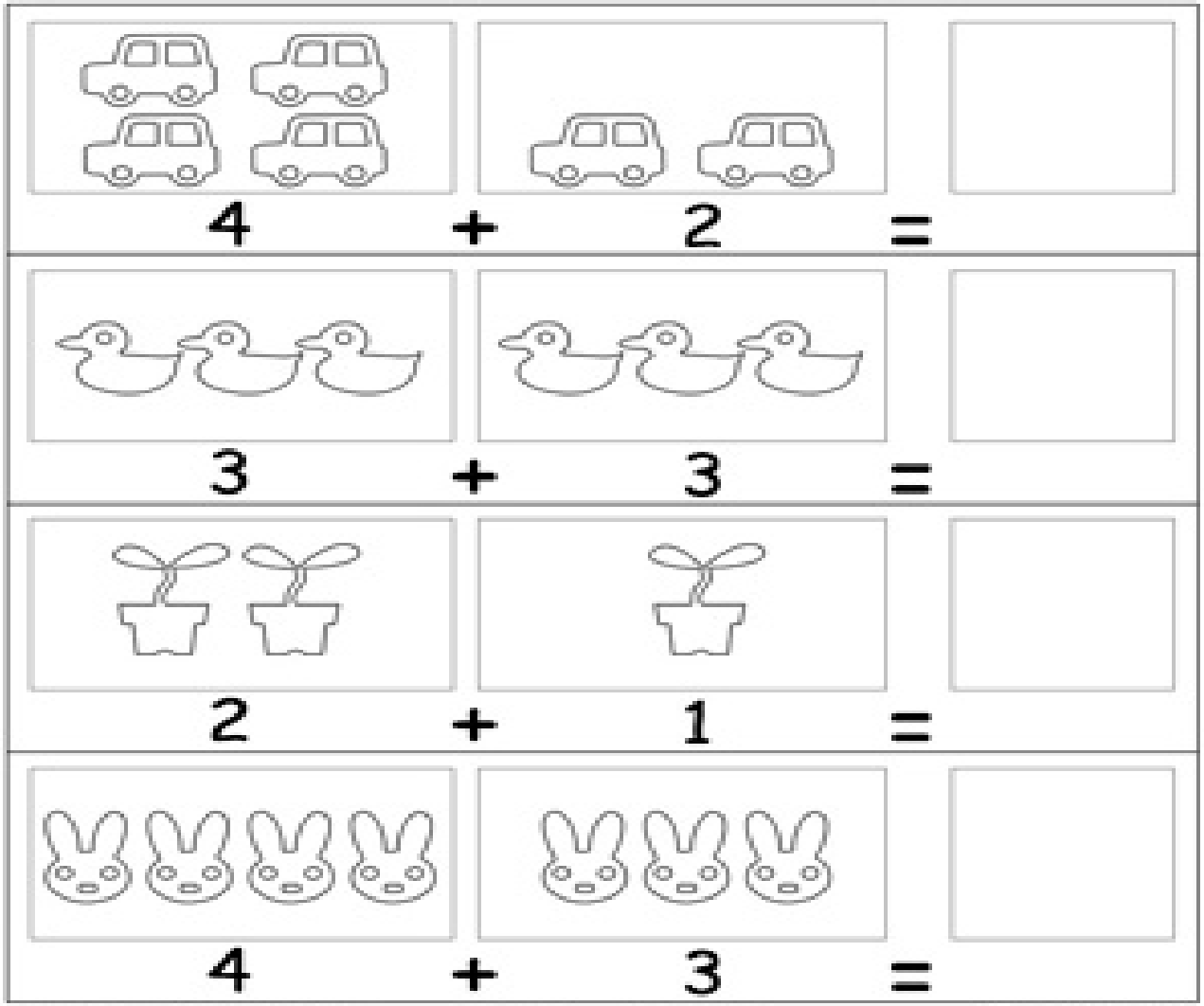

Count, add and write the correct number in the box

Copyright www.myteachingstation.com