Name:_____

CCSS 3.OA.3 Use multiplication and division within 100 to solve …..

Multiplication

Directions: How many cookies are there? Circle the multiplication problem illustrated in the picture.

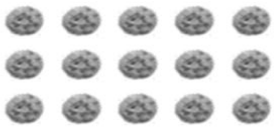	2 × 10=20	3 × 5=15
	3 × 6=15	4 × 6=24
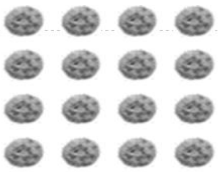	2 × 8=16	4 × 6=24
	4 × 4=16	5 × 4=16
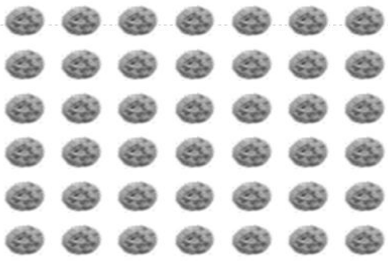	6 × 9=42	4 × 4=16
	7 × 6=42	6 × 6=36
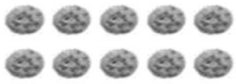	3 × 3=9	2 × 10=20
	2 × 5=10	5 × 3=15

© www.2ndgradeworksheets.net