Name: _____

Solids and Polygons

Write the name of each shape.

Word Box
(You will not use all of the words)

cylinder	rectangular prism	cube	sphere
octagon	pentagon	hexagon	rectangle
parallelogram	triangle	square	trapezoid

1. 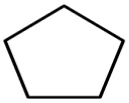
_____

2. 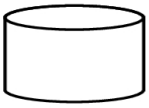
_____

3. 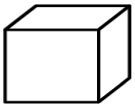
_____

4. 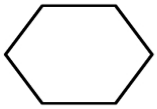
_____

5. 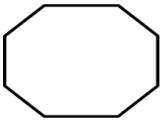
_____

6. 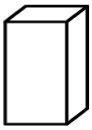
_____

7. 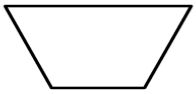
_____

8. 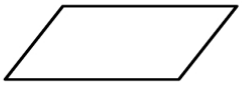
_____

9. 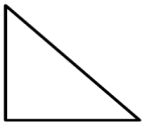
_____