Name: _____ Date: _____

SKIP COUNTING BY 5'S

Count by 5's and write the missing number.

1.	5			20	
2.	10				30
3.	45		55		
4.		50			65
5.		25		35	