Math: Parallel and Perpendicular Lines

Name _____ Date _____

Identifying Parallel and Perpendicular Lines

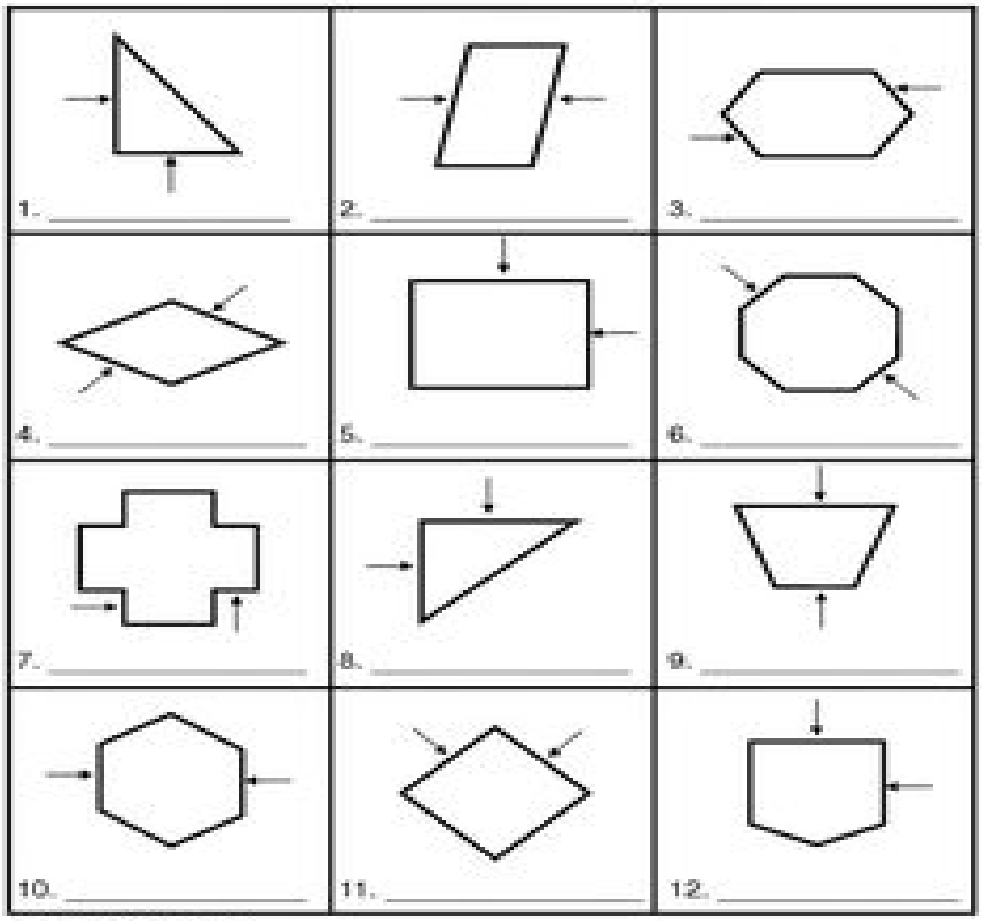

For each figure below, describe the relationship between the lines indicated.
Write *parallel* or *perpendicular* in the space provided.

© 2010 abcteach.com