Name:

Date:

COUNTING WINTER ITEMS

Direction: Count the winter items. Circle the correct number.

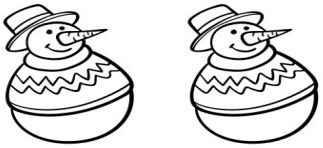

2 1 4

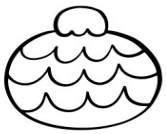

5 3 1

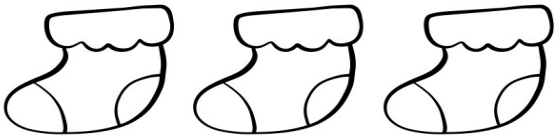

2 4 3

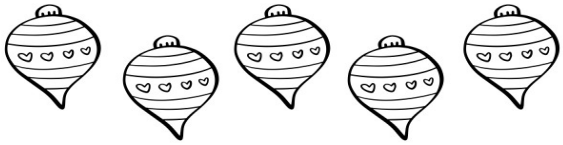

1 3 5

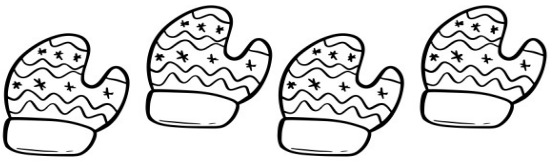

4 6 5

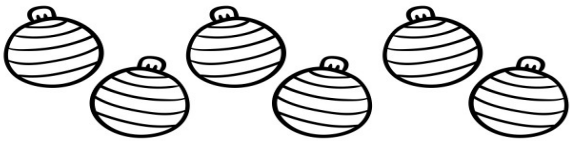

5 7 6

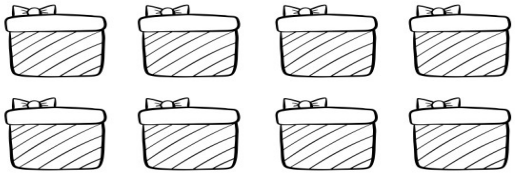

7 8 6

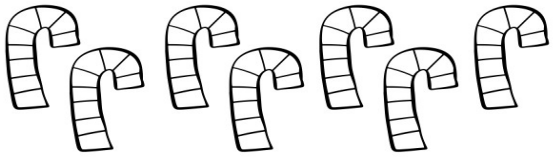

5 7 8