Name _____ Date _____

Prime Factorization Practice
Difficulty Level: ★ ☆ ☆ ☆ ☆

Directions: Find the prime factors for the numbers below. You may need a piece of scratch paper to complete these problems.

1. 10
   ___ x ___ = 10
2. 25
   ___ x ___ = 25
3. 21
   ___ x ___ = 21
4. 6
   ___ x ___ = 6
5. 26
   ___ x ___ = 26
6. 15
   ___ x ___ = 15
7. 38
   ___ x ___ = 38
8. 9
   ___ x ___ = 9
9. 33
   ___ x ___ = 33

For more free printables, please visit www.timvandevall.com
Created by Tim van de Vall | Copyright © 2013 Dutch Renaissance Press LLC