Counting Coins

Name: _____

Count each set of coins and write the answer.

1. 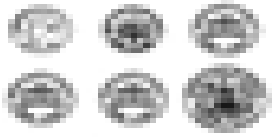 48¢	2. 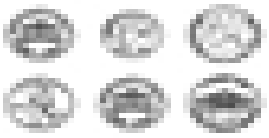 _____	3. 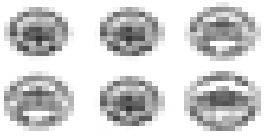 _____
4. 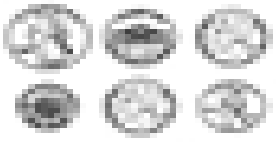 _____	5. 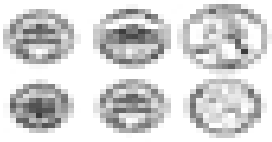 _____	6. 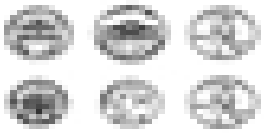 _____
7. 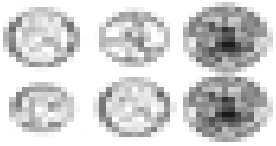 _____	8. 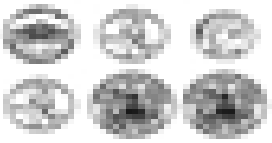 _____	9. 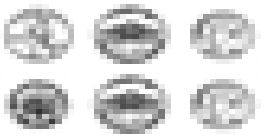 _____
10. 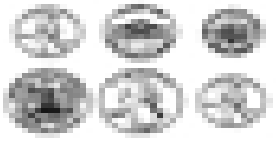 _____	11. 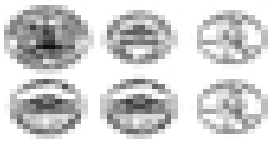 _____	12. 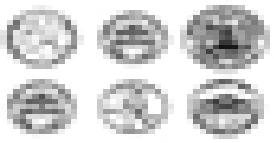 _____